Name..... Class.....

ADDITION

Solve and write the sum.

▲ + 2	
12	14
15	
11	
16	
18	

▲ + 3	
17	
12	
16	
15	
14	

▲ + 4	
14	
16	
12	
11	
13	

▲ + 5	
13	
11	
14	
15	
12	

KidsNest.in

KidsNest.in

This worksheet is from KidsNest.in