Name..... Class.....

COUNT & MARK

Count the space elements in each box
and mark the correct number

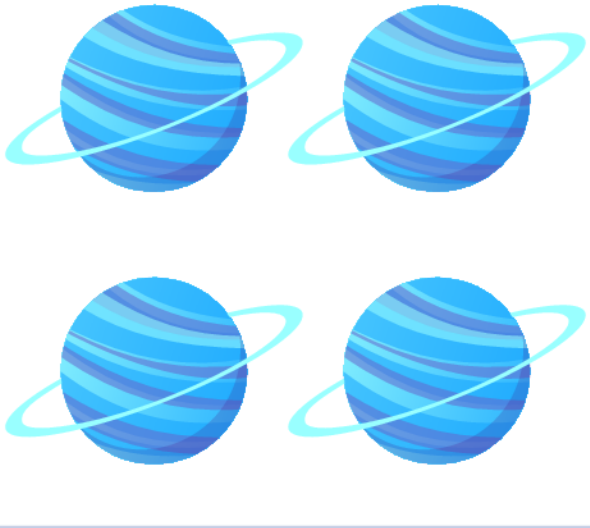

4 1 3 2

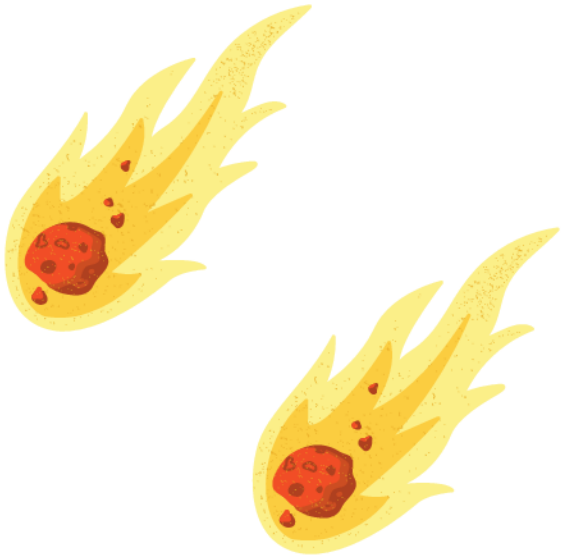

2 3 5 7

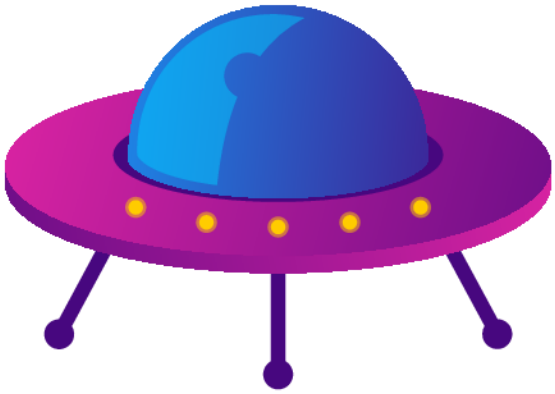

2 1 5 4

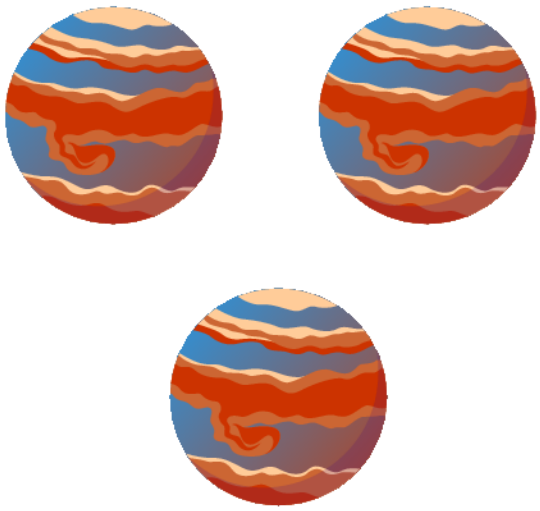

8 7 4 3

KidsNest.in

KidsNest.in

This worksheet is from KidsNest.in