Name: _____ Date: _____ Class: _____

# WHICH IS THE LONGEST?

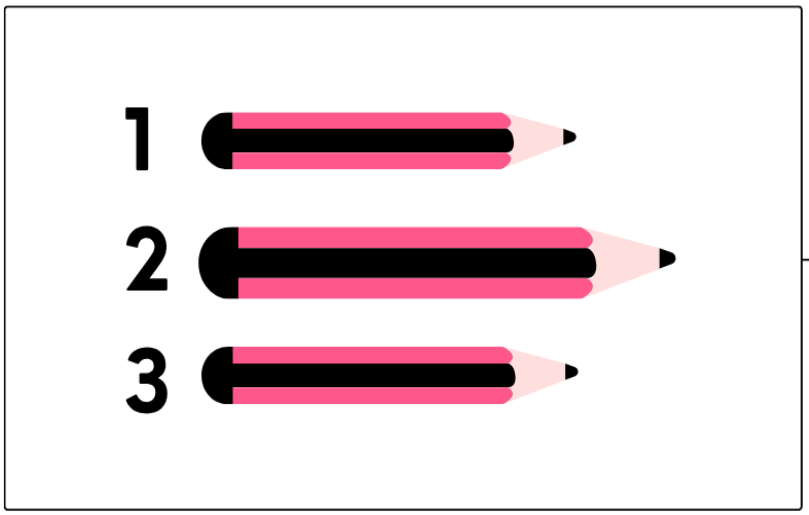

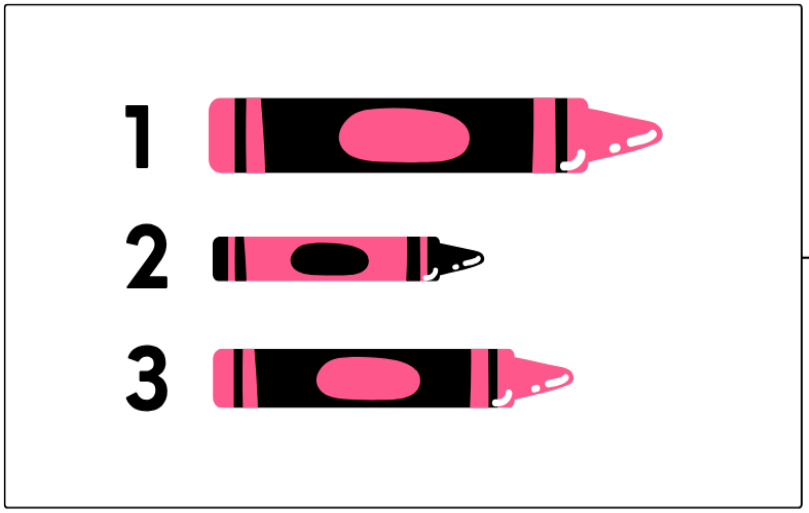

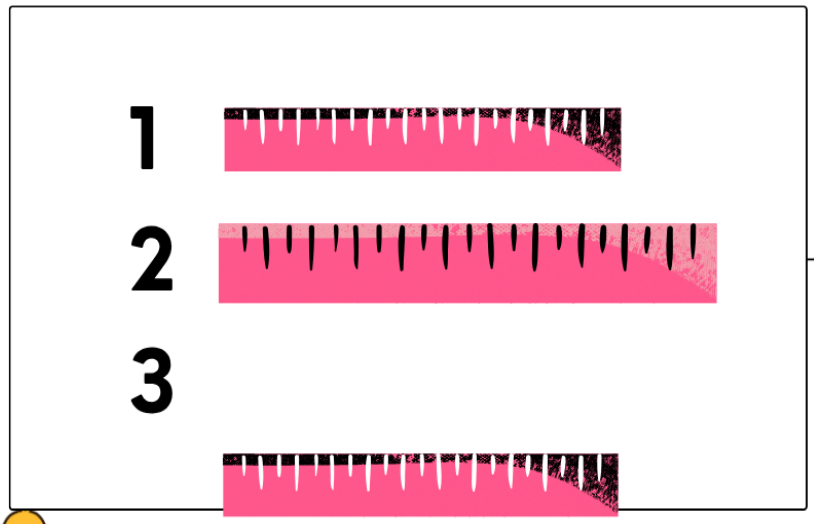

Compare the objects in each group.

Write the number of the longest object in the box below.

KidsNest.in

This worksheet is from KidsNest.in